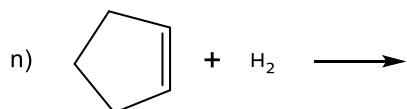

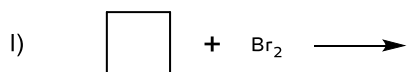
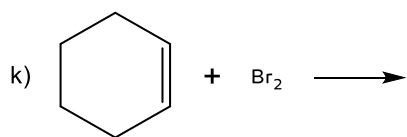
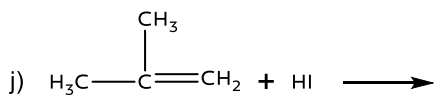
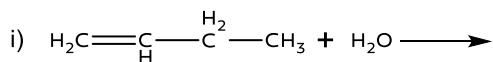
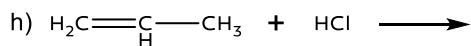
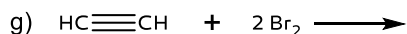
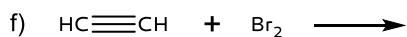
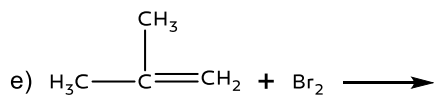
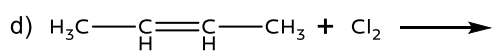
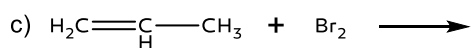
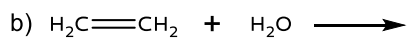
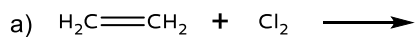


LISTA DE EXERCÍCIOS – REAÇÕES ORGÂNICAS II

(AQ) Complete as reações de adição abaixo, escrevendo os nomes dos produtos orgânicos formados (pela regra da IUPAC):



GABARITO

